KS1, Year 2

Getting home

PUPIL WORKSHEET

Activity:

1.

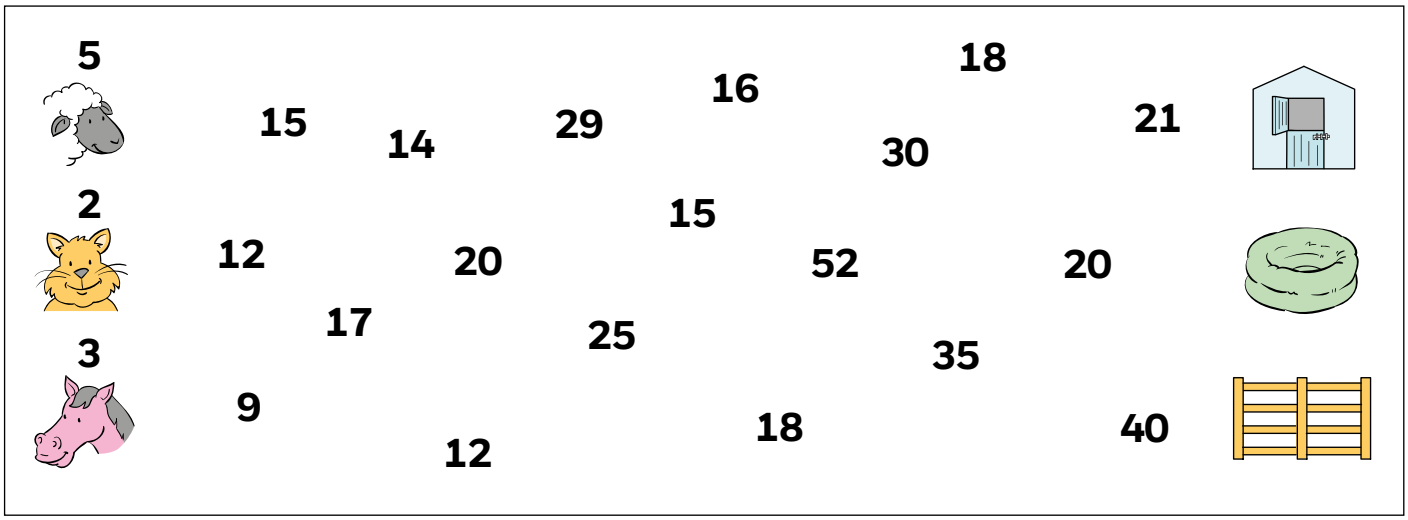

Can you help the animals follow their multiple trails to find their way home?
2. Use a pen or pencil to draw a trail from each animal visiting only numbers that appear in each times table.
3. Can you write the next multiple on the home of each animal?
4. Can you circle any numbers no animal has visited?
5. Why were these numbers not visited?

Find out more about Numicon at:
oxfordprimary.co.uk/numicon

Find more activities for Numicon on:
oxfordowl.co.uk

© Oxford University Press 2023

NSPCC

*Supported by

OXFORD UNIVERSITY PRESS

©NSPCC 2023. National Society for the Prevention of Cruelty to Children.
Registered charity England and Wales 216401, Scotland SC037717 and Jersey 384.

*Number Day is supported by Oxford University Press, led by NSPCC.

KS1, Year 2

Getting home

PUPIL WORKSHEET

Extra challenge:

1.

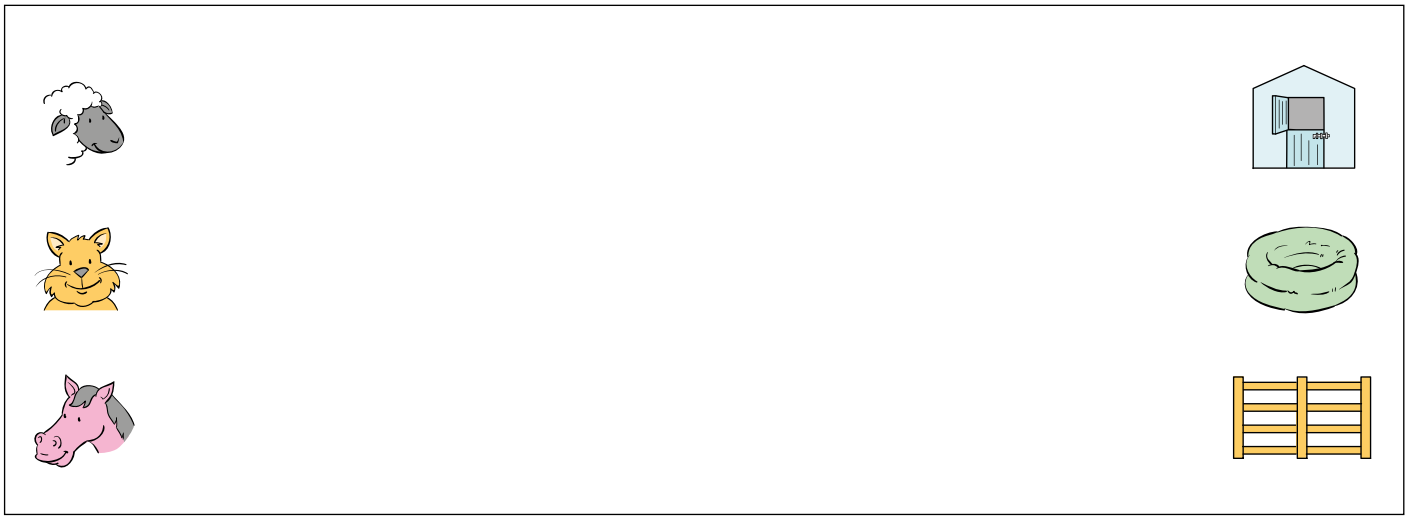

Can you make some new routes home using 3 different times tables?

Find out more about Numicon at:
oxfordprimary.co.uk/numicon

Find more activities for Numicon on:
oxfordowl.co.uk

© Oxford University Press 2023

NSPCC

©NSPCC 2023. National Society for the Prevention of Cruelty to Children.
Registered charity England and Wales 216401, Scotland SC037717 and Jersey 384.

*Supported by

OXFORD UNIVERSITY PRESS

*Number Day is supported by Oxford University Press, led by NSPCC.

KS1, Year 2

Getting home

TEACHER NOTES

Answers:

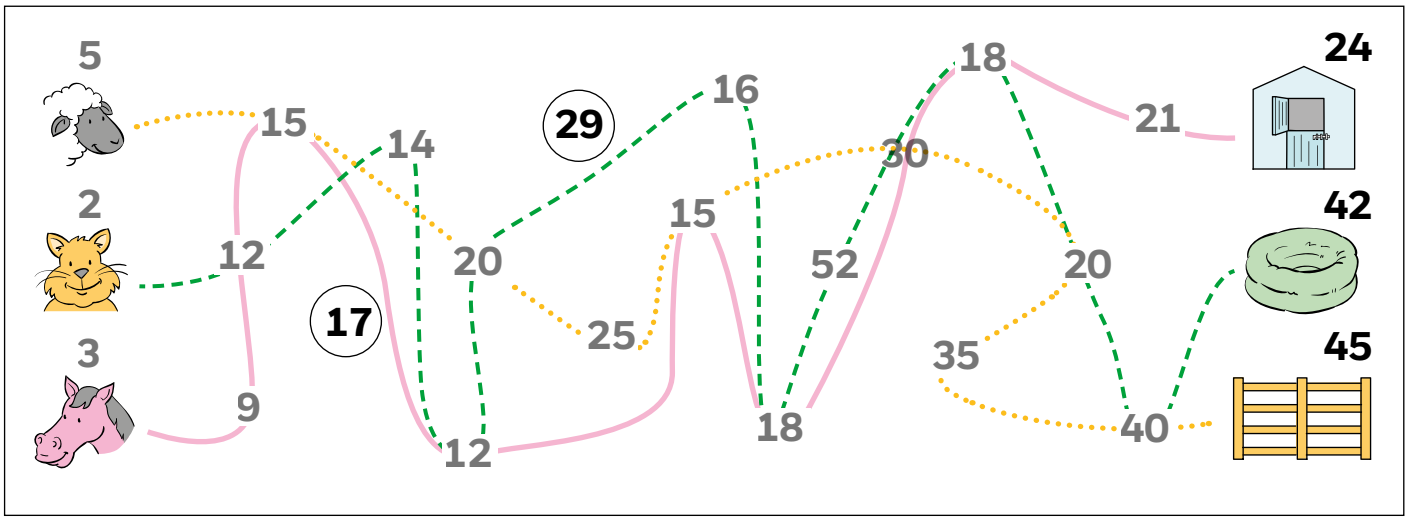

The numbers 17 and 29 are not visited by any of the animals because they don't appear in the 2, 3 or 5 times tables.

Find out more about Numicon at:
oxfordprimary.co.uk/numicon

Find more activities for Numicon on:
oxfordowl.co.uk

© Oxford University Press 2023

NSPCC

*Supported by

OXFORD UNIVERSITY PRESS

©NSPCC 2023. National Society for the Prevention of Cruelty to Children.
Registered charity England and Wales 216401, Scotland SC037717 and Jersey 384.

*Number Day is supported by Oxford University Press, led by NSPCC.